NAME _____

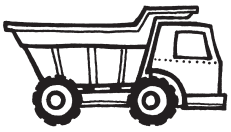

Adding Groups

❶ Count the toys in each group.
❷ Write the numbers.
❸ Write how many in all.

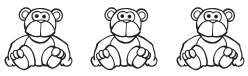
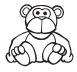

_____ and _____ are _____ in all.

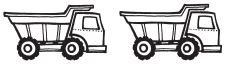
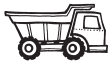

_____ and _____ are _____ in all.

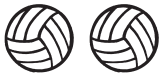
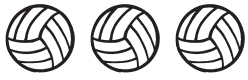

_____ and _____ are _____ in all.

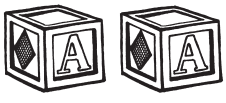
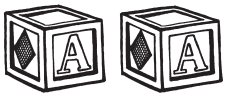

_____ and _____ are _____ in all.

© Waterford Institute, Inc.